Creating Clocks Name:

Draw the hour and minute hand on the clock so it represents the time shown.

1)

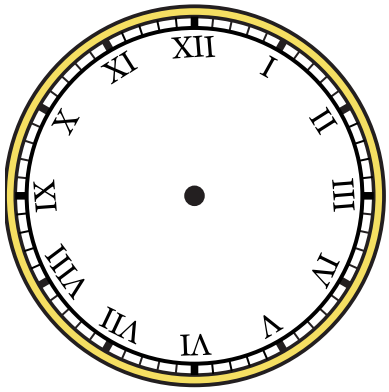

10:15

2) 1:45

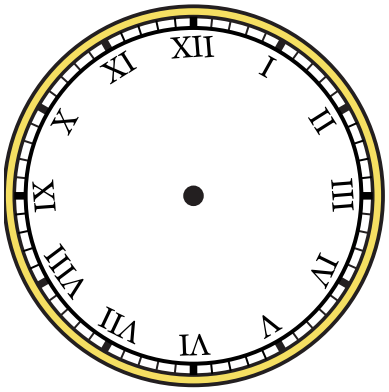

3) 6:30

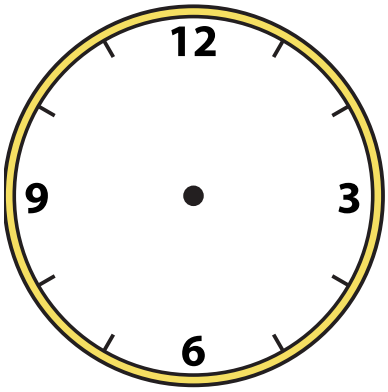

4) 5:30

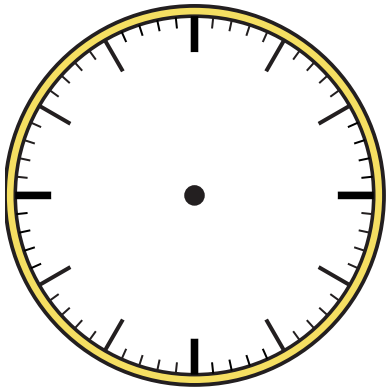

5) 7:45

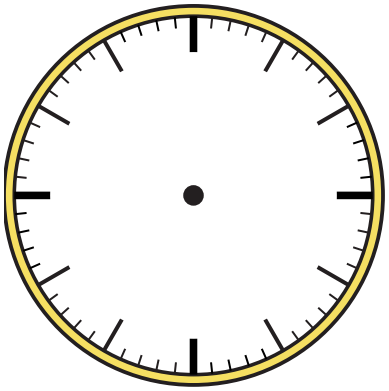

6)

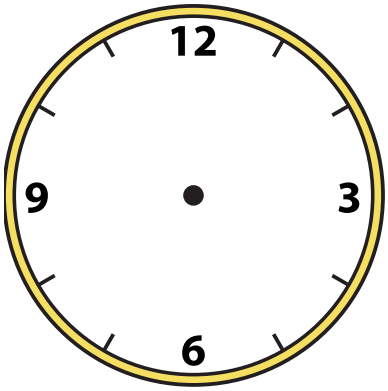

10:00

7) 2:00

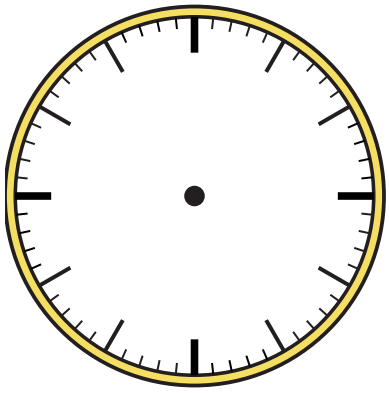

8)

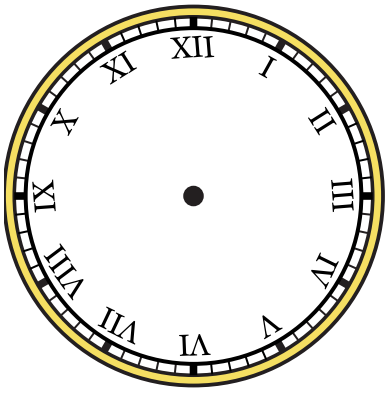

12:30

9) 9:15

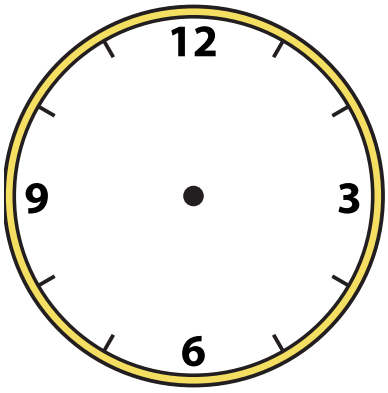

1-9	89	78	67	56	44	33	22	11	0

Draw the hour and minute hand on the clock so it represents the time shown.

1)

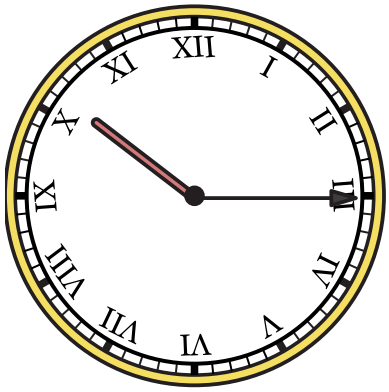

10:15

2) 1:45

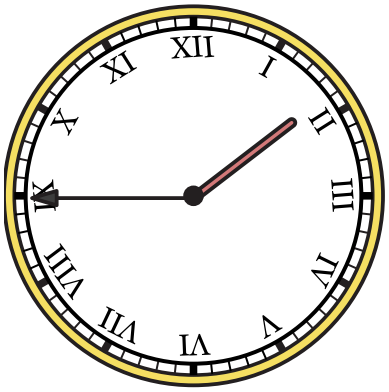

3) 6:30

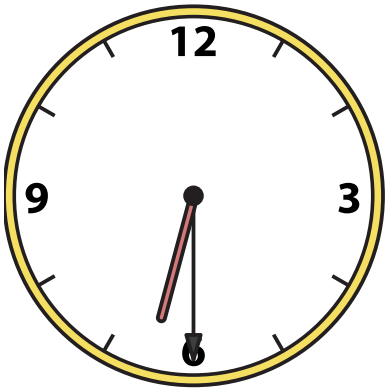

4) 5:30

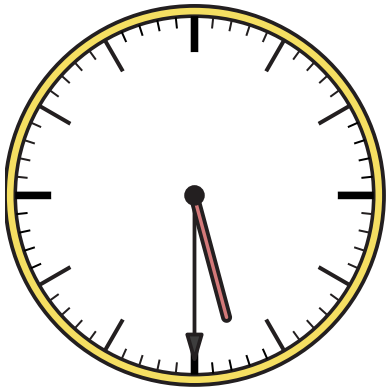

5) 7:45

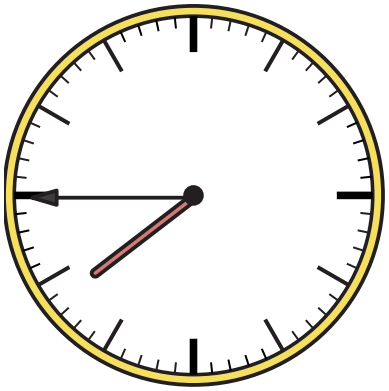

6)

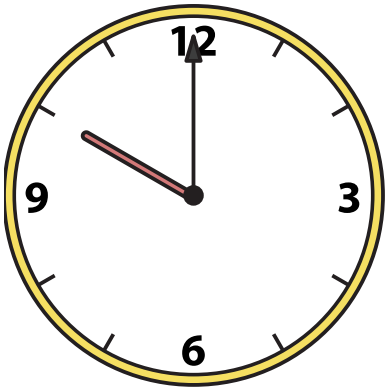

10:00

7) 2:00

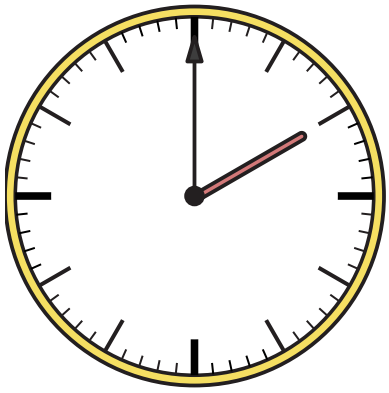

8)

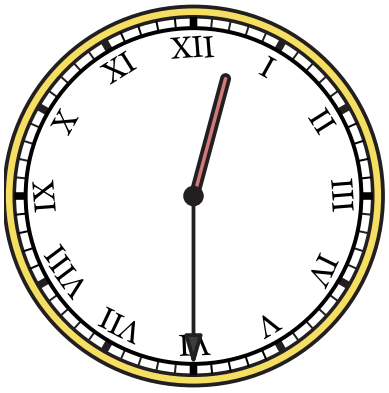

12:30

9) 9:15

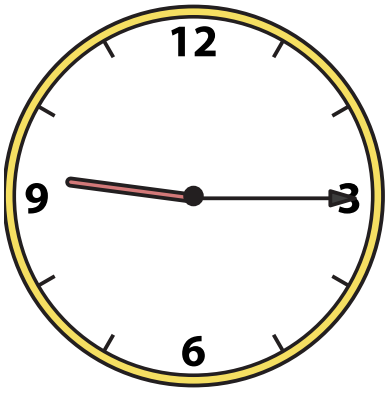

1-9	89	78	67	56	44	33	22	11	0